# COUNTING OBJECTS TO 30 SHEET 1A

These objects have been put into groups of 10. Help Newton to count them.

1) 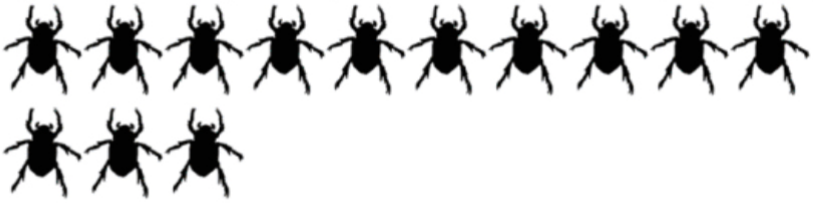

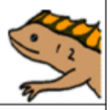

How many?

2) 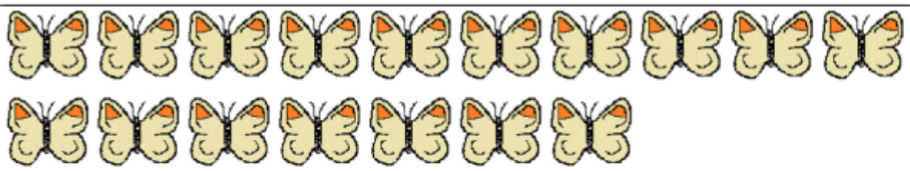

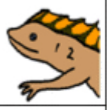

How many?

3) 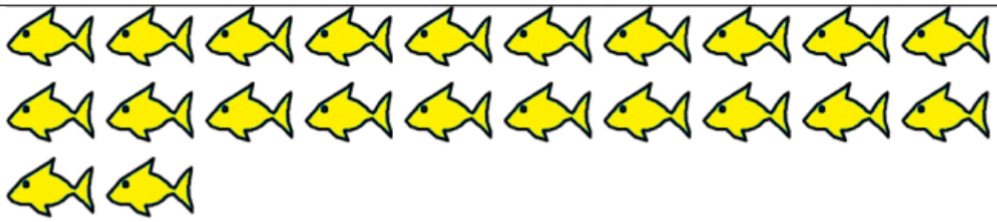

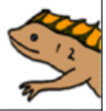

How many?

4) 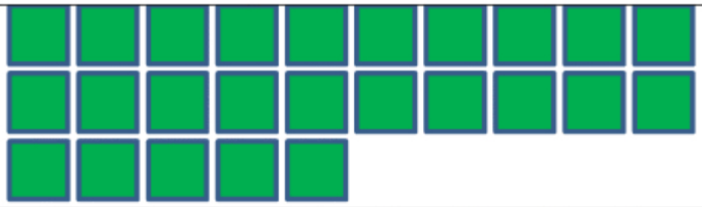

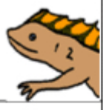

How many?

5) 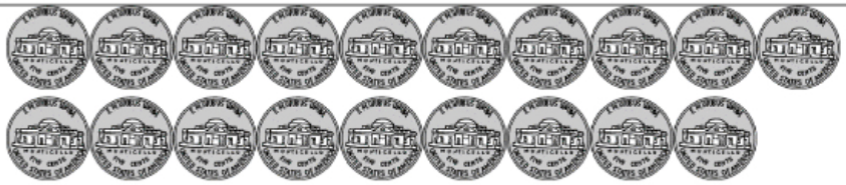

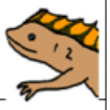

How many?

6) 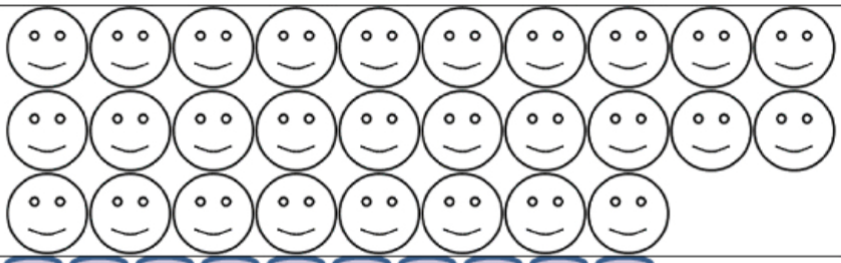

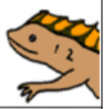

How many?

7) 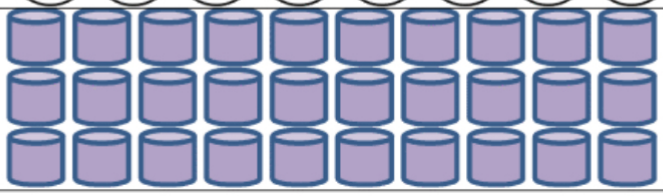

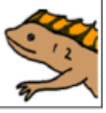

How many?

Draw a set if 10 things.

# COUNTING OBJECTS TO 30 SHEET 2B

Draw rings around groups of ten objects to help you count them.

1) 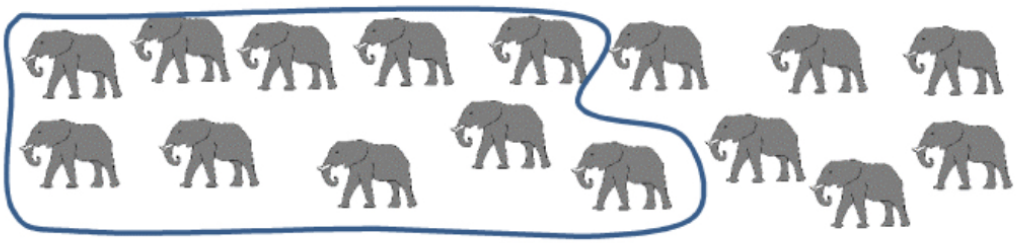

How many?

2) 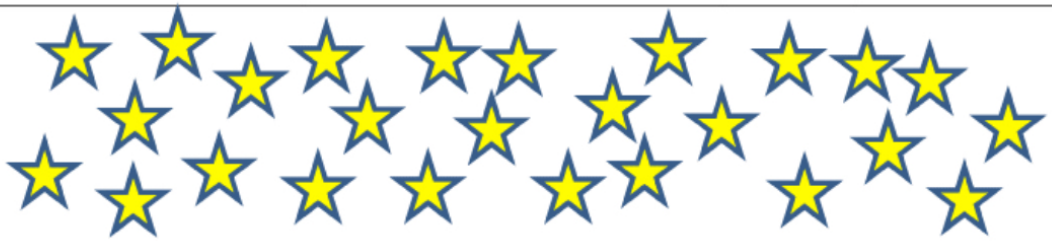

How many?

3) 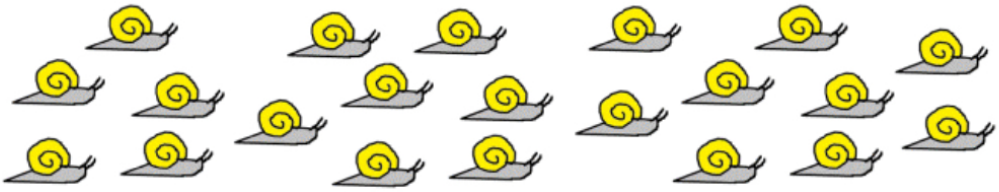

How many?

4) 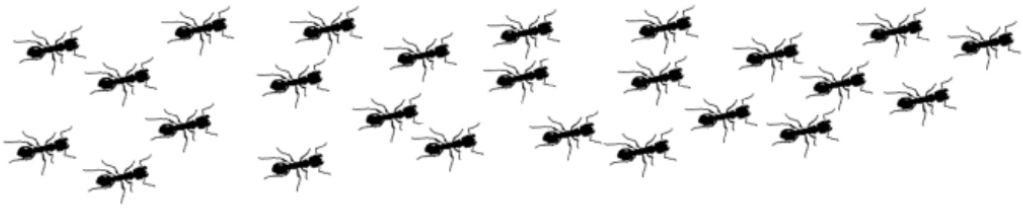

How many?

5) 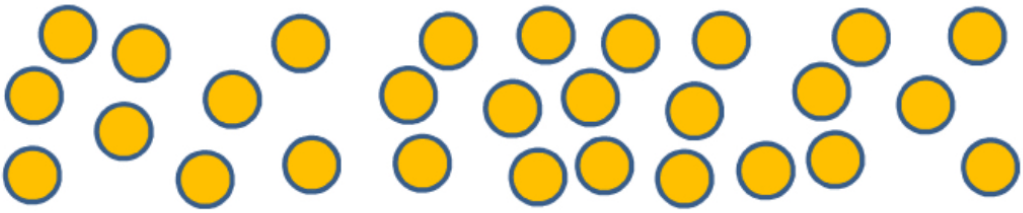

How many?

6) 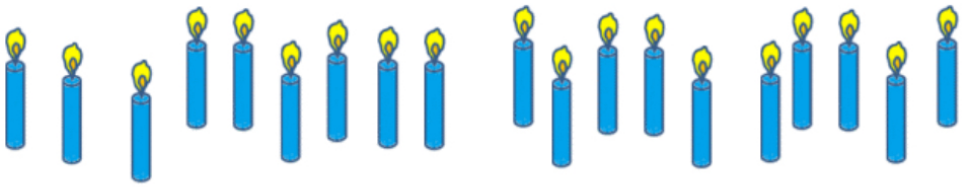

How many?

Draw a set if 15 things.

# COUNTING OBJECTS TO 30 SHEET 1B

These objects have been put into groups of 10. Help Newton to count them.

1) 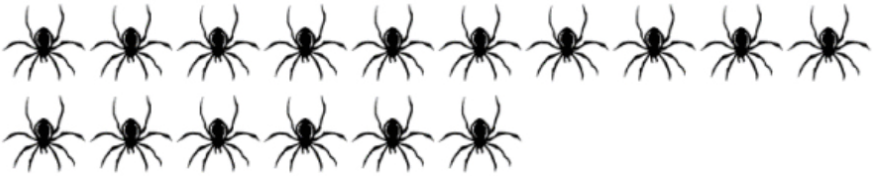

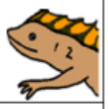

How many?

2) 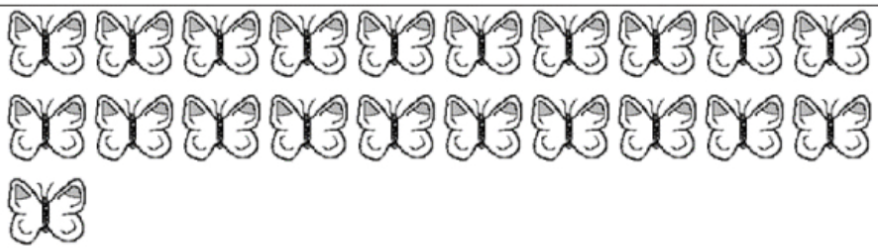

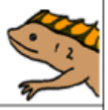

How many?

3) 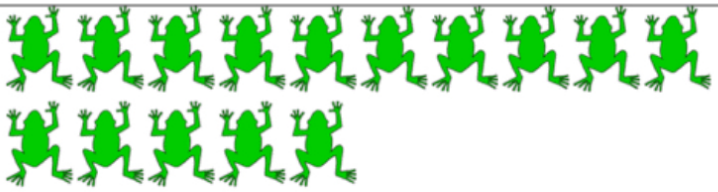

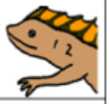

How many?

4) 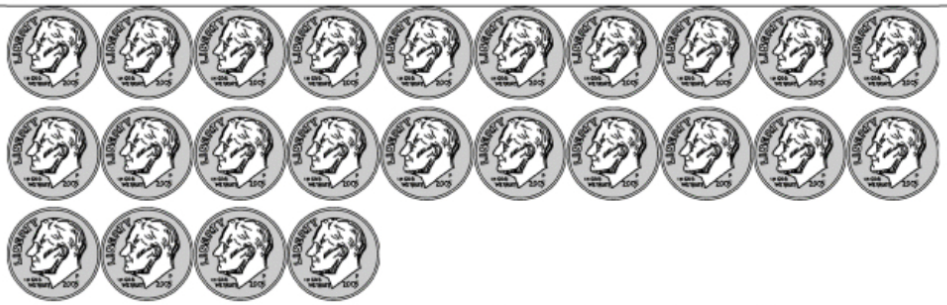

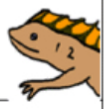

How many?

5) 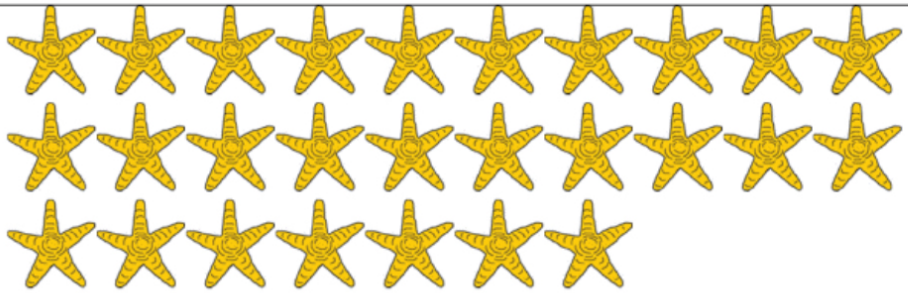

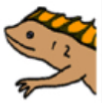

How many?

6) 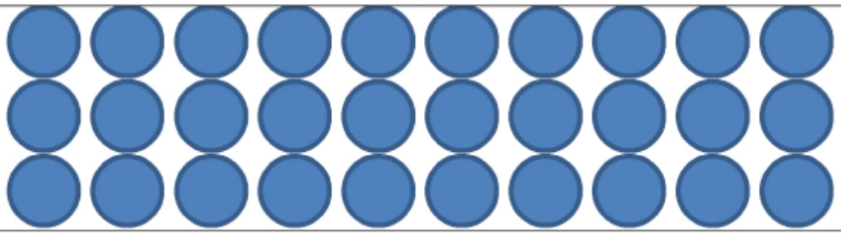

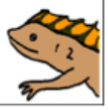

How many?

Draw a set if 20 things.

# COUNTING OBJECTS TO 30 SHEET 1C

Count the number of objects in each picture.

1)

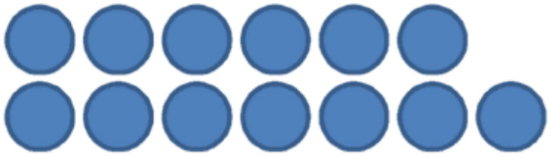

How many? _____

2)

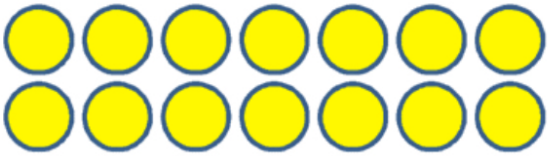

How many? _____

3)

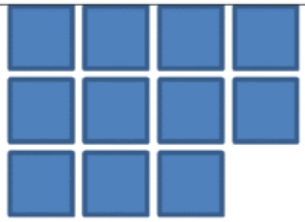

How many? _____

4)

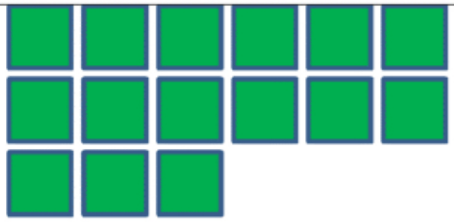

How many? _____

5)

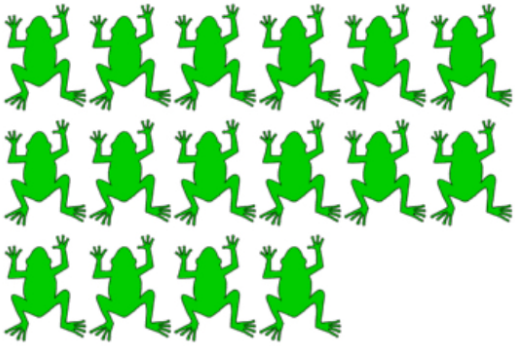

How many? _____

6)

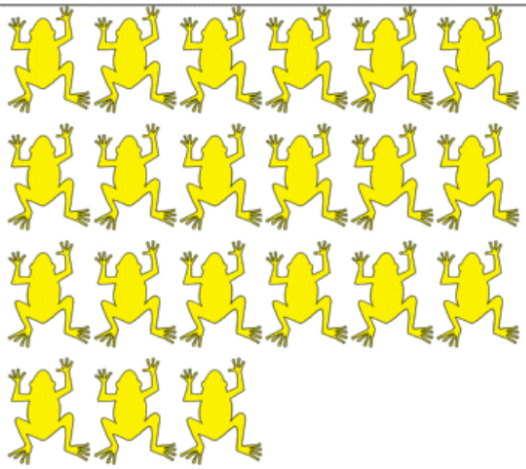

How many? _____

7)

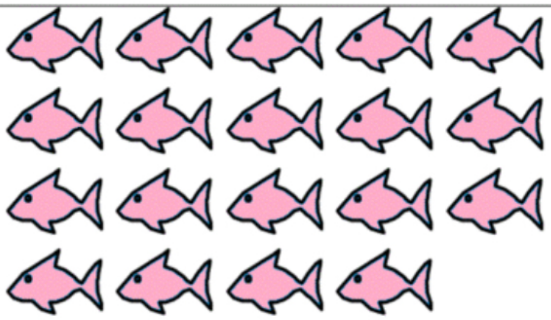

How many? _____

8)

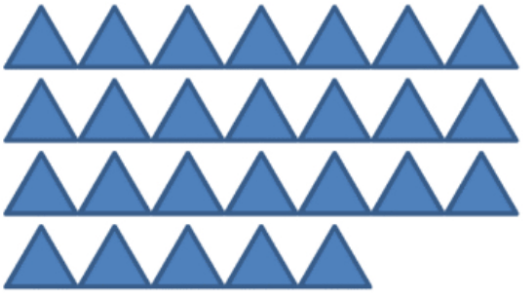

How many? _____

Draw a set if 25 things.

# COUNTING OBJECTS TO 30 SHEET 1D

Count the number of objects in each picture.

| | |
|---|---|
| 1) 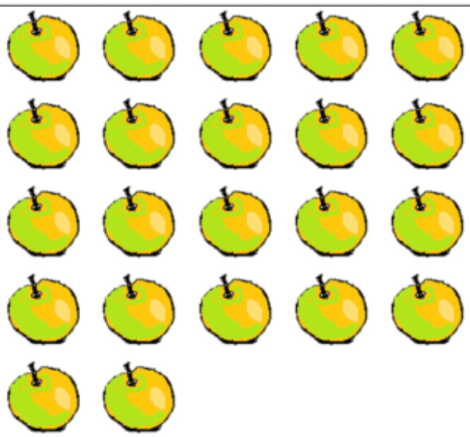 | 2) 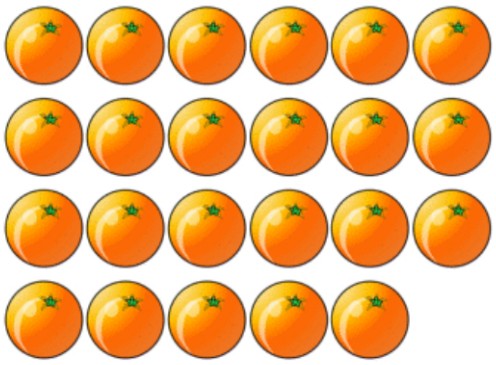 |
| How many? _____ | How many? _____ |
| 3) 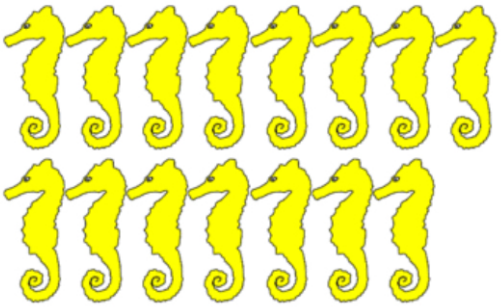 | 4) 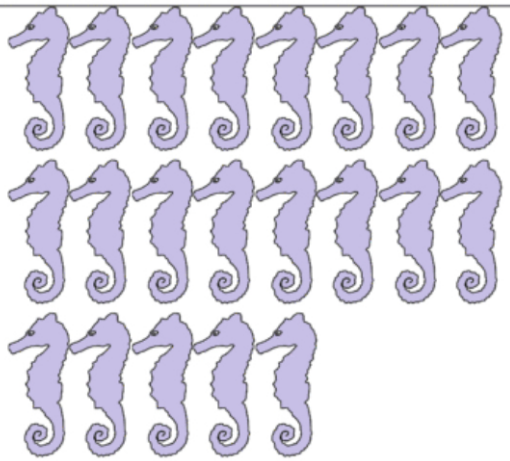 |
| How many? _____ | How many? _____ |
| 5) 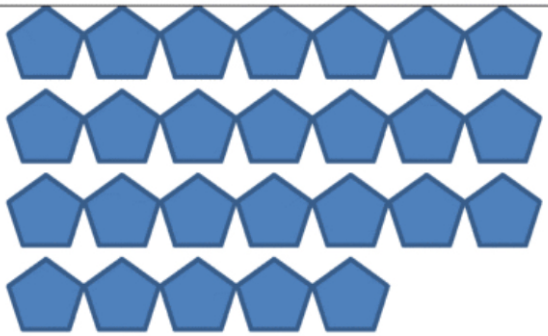 | 6) 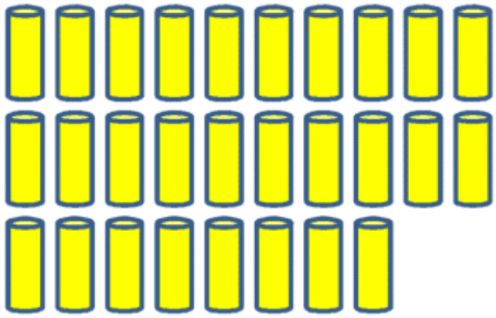 |
| How many? _____ | How many? _____ |

Draw a set if 30 things.